5. SINIF

İNGİLİZCE - 1 . DÖNEM

İNGİLİZCE

1. DÖNEM

NARTEST İLE DAİMA BİR ADIM ÖNDESİNİZ.

TAMAMEN ÜCRETSİZ
SINAV ÖNCESİ NARTEST-OMAGE HEDİYESİDİR!

CEVAP ANAHTARI
www.altinkarne.com
Ücretsiz Dokümanlarda

Dijital Kitap | Akıllı Tahta | Dijital Çözüm

www.altinkarne.com

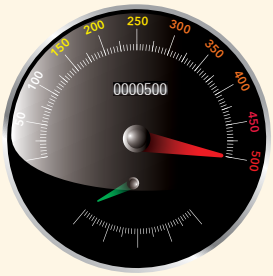

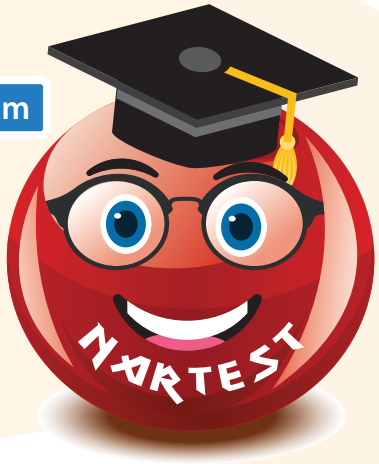

AltınNokta OMAGE

İNGİLİZCE

5. SINIF

1.

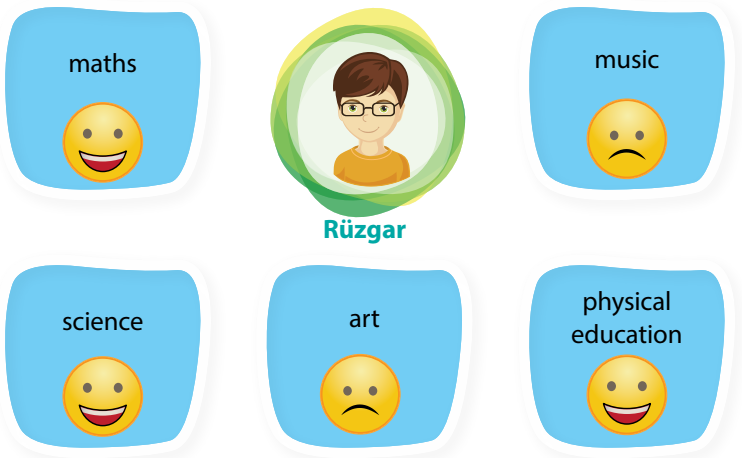

Which of the following is TRUE according to the information above?

A) He enjoys music, but he doesn't like science.

B) He likes drawing pictures.

C) He dislikes sports.

D) He likes doing experiments and solving problems.

2.

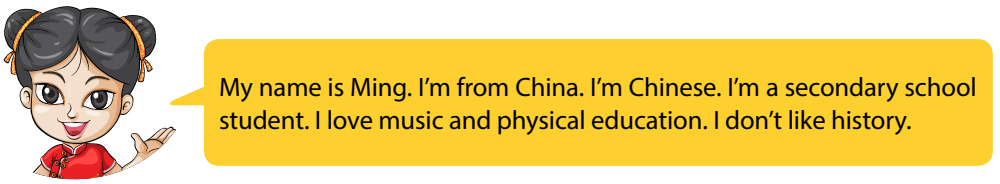

There is NO information about her _____ .

Choose the best option to complete the sentence.

A) age

B) nationality

C) country

D) favorite classes

3. Mario makes a list of weekdays, but he does not follow the correct order.

Monday
Wednesday
Tuesday
Thursday
Friday

Which change can give the correct order of the list?

A) Monday → Friday
B) Wednesday → Tuesday
C) Thursday → Tuesday
D) Tuesday → Friday

4.

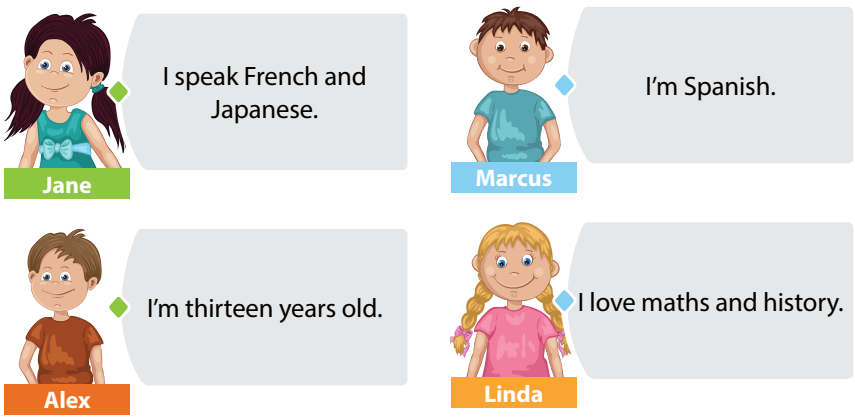

Which of the following is WRONG according to the information above?

A) Jane → languages
B) Marcus → nationality
C) Alex → age
D) Linda → country

5.

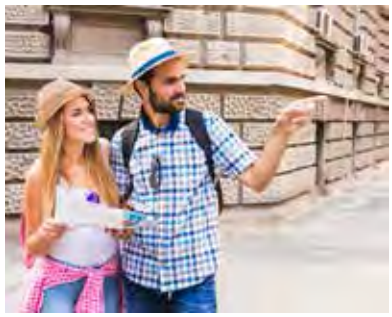

Jimmy : Excuse me, how can I go to the hospital?

Melissa : Go straight ahead and take the second left. It's on your right.

Which sign is ODD according to Melissa's directions?

A) 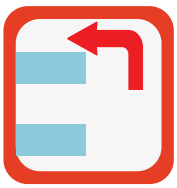

B) 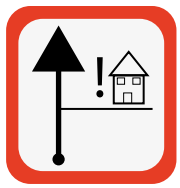

C) 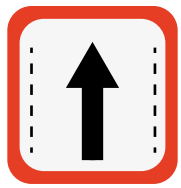

D) 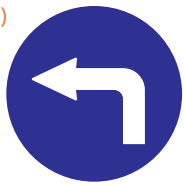

6.

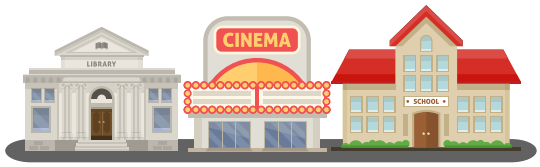

The cinema is _____ the library and the school.

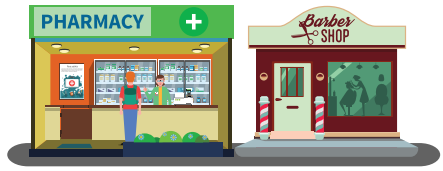

The pharmacy is _____ the barber's.

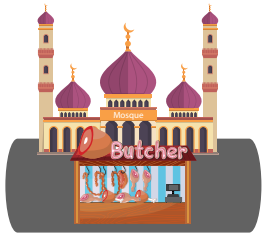

The butcher's is _____ the mosque.

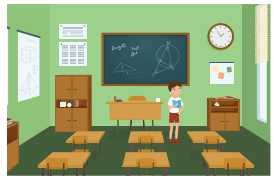

The boy is _____ the classroom.

Which of the following DOES NOT fill in a blank?

A) in B) under C) next to D) between

7. The museum is between the stationery store and the grocery shop.

Which picture shows the correct location of the museum?

A)

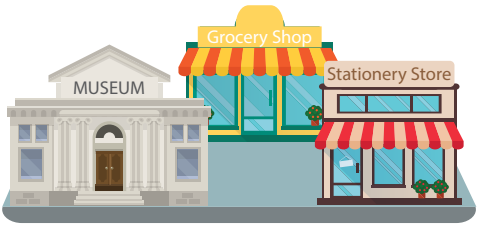

B)

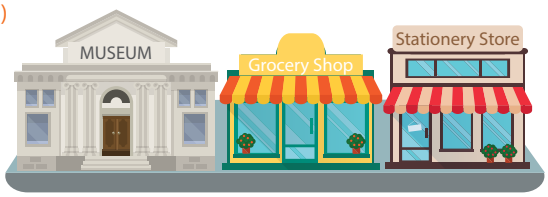

C)

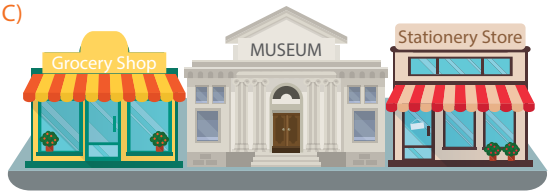

D)

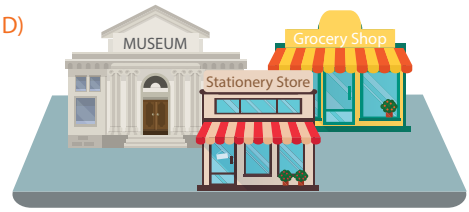

8.

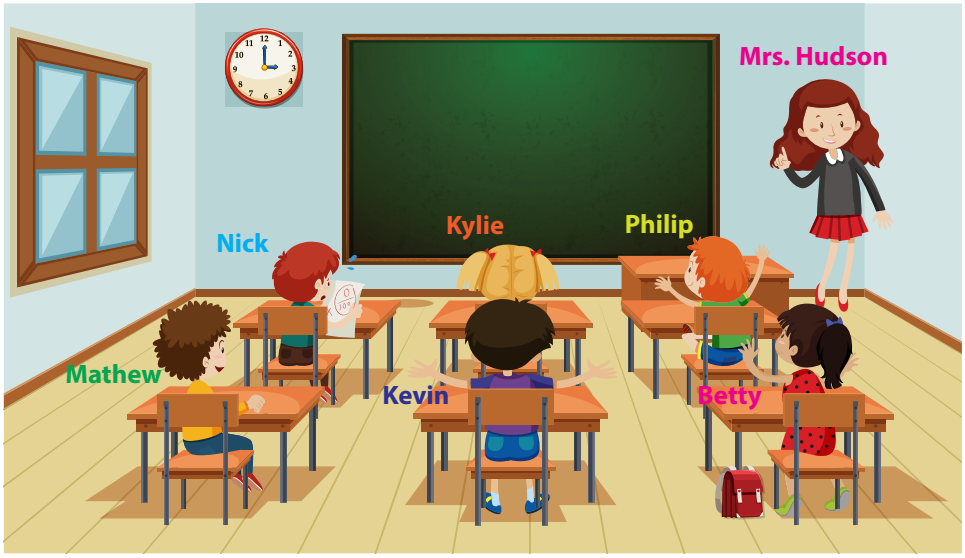

Which of the following is CORRECT according to the picture?

A) Kylie is between Nick and Philip.

B) Mathew is in front of Kevin.

C) Philip is next to Nick.

D) Betty is behind Mrs. Hudson.

9.

	Wilma	Anthony	Felicia
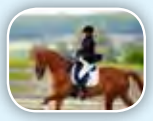	😄	😄	😄
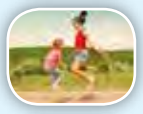	☹️	☹️	😄
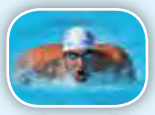	😄	😄	☹️
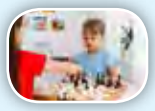	☹️	☹️	😄

According to the table, _____ .

A) Wilma and Anthony dislike swimming

B) Felicia enjoys skipping rope and playing chess

C) Anthony hates riding a horse

D) Wilma and Felicia love playing chess

10.

	_____ ?
Marla	Yes and I am very good at it.
Betty	No, but I can play chess.
Tom	No, I can't.
Ron	Yes, it is my favorite game.

Which question do they answer?

A) Can you play chess?

B) Can you play checkers?

C) What is your favorite game?

D) Do you like checkers?

11.

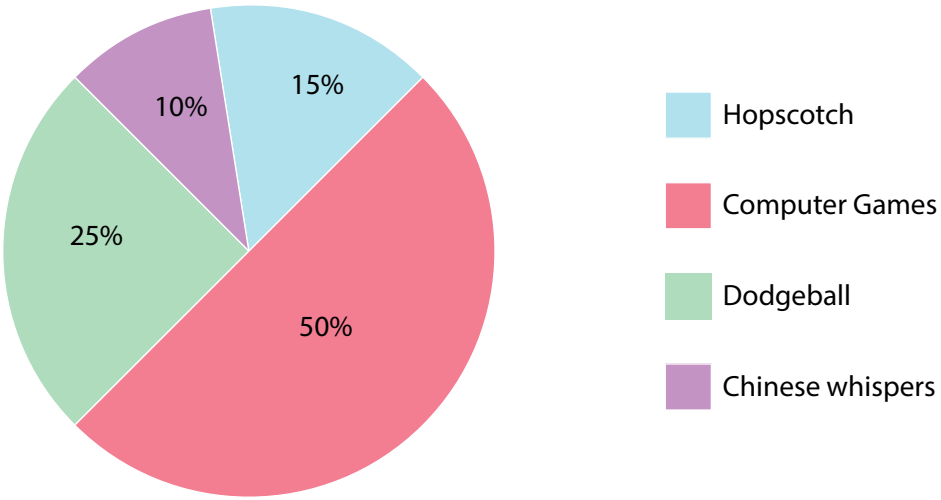

The chart below shows 100 students' favorite games in a secondary school. Answer the question according to it.

Which of the following is CORRECT according to the chart?

A) Fifty students like playing computer games.

B) Dodgeball is their favorite game.

C) Nobody likes Chinese whispers.

D) Twenty-five students enjoy playing hopscotch.

12. Helen and Julia want to have an activity together. Here are the lists of their interests.

Helen's Interests	Julia's Interests
➤ riding a horse	➤ going to the pool
➤ skipping rope	➤ cycling
➤ swimming	➤ table tennis

Which activity should they choose?

A) 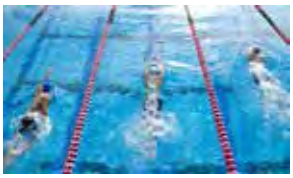

B) 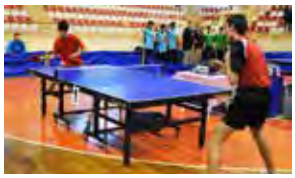

C) 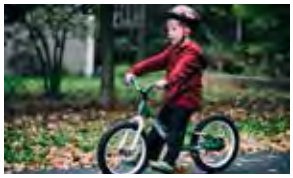

D) 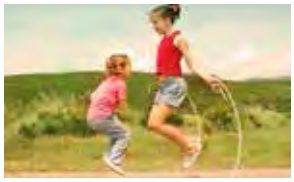

13. The table below shows Teresa's weekly activities.

Day	Time	Activity
Monday	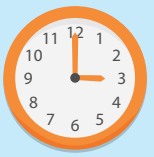	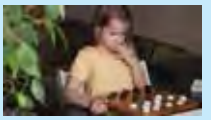
Friday	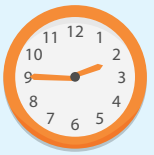	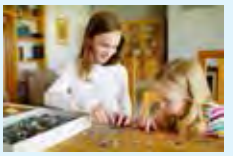
Saturday	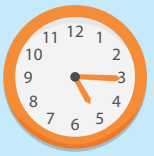	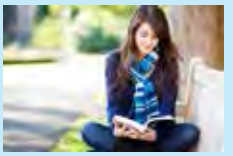
Sunday	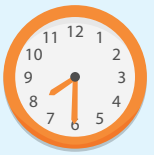	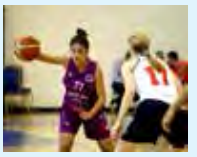

Teresa _____ .

Choose the correct option to complete the sentence according to the table.

A) does puzzles at the weekend

B) plays chess on the first day of the week

C) reads a book at quarter past five

D) plays basketball on a weekday

14.

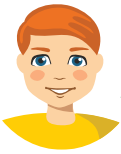

Liam

What time do you _____ breakfast?

At half past three.

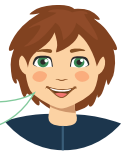

Bran

A) do

B) have

C) go

D) order

15.

	12:30	2:15	4:45
Amanda	have lunch	play computer games	do homework
Cercei	play basketball	watch TV	go jogging
Tywin	play guitar	go online	have a shower

Which of the following is CORRECT according to the table?

A) Tywin plays the guitar at quarter past twelve.

B) Cercei goes jogging at quarter to four.

C) Amanda has lunch at half past twelve.

D) Tywin goes online at quarter to two.

16. Helin has some English homework. She makes a list of numbers, but she makes three mistakes.

21 →	twenty-one	80 →	eighteen
12 →	twenty	45 →	forty-five
36 →	thirty-six	93 →	ninety-three
19 →	ninety	29 →	twenty-nine
74 →	seventy-four	36 →	thirty-six

Which option shows her mistakes?

A) 36 / 74 / 45 B) 12 / 19 / 80 C) 21 / 19 / 93 D) 12 / 80 / 29

17.

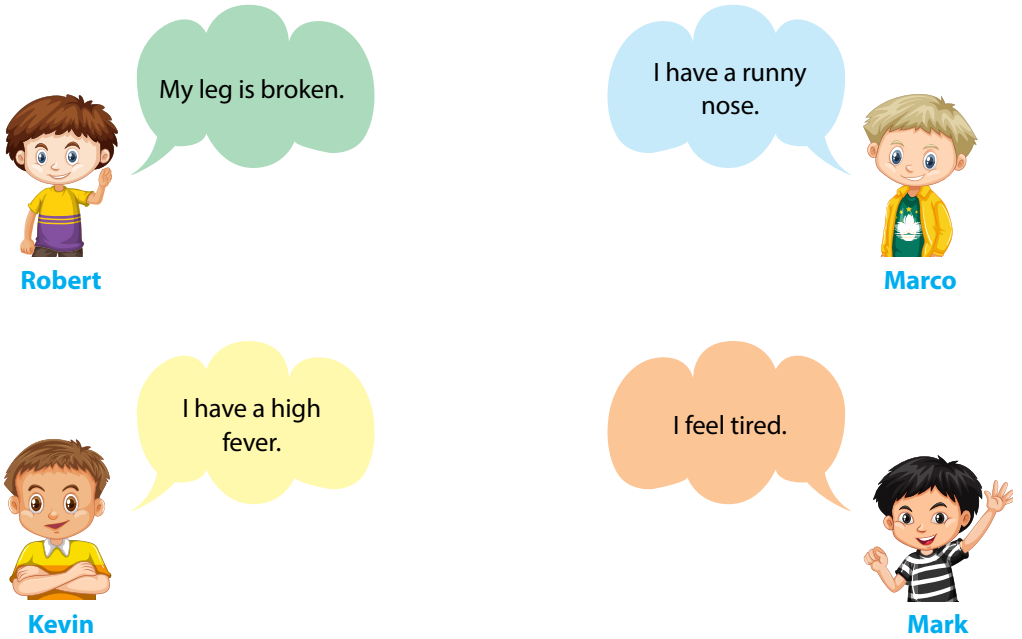

Who needs tissues?

A) Robert B) Marco C) Kevin D) Mark

18. **I.** Melissa has the flu. → She should brush her teeth.

II. Jamie has a toothache. → He should see a dentist.

III. Sarah feels cold. → She needs a blanket.

IV. Teresa has a headache. → She needs some pills.

Which suggestion IS NOT correct?

A) I B) II C) III D) IV

19.

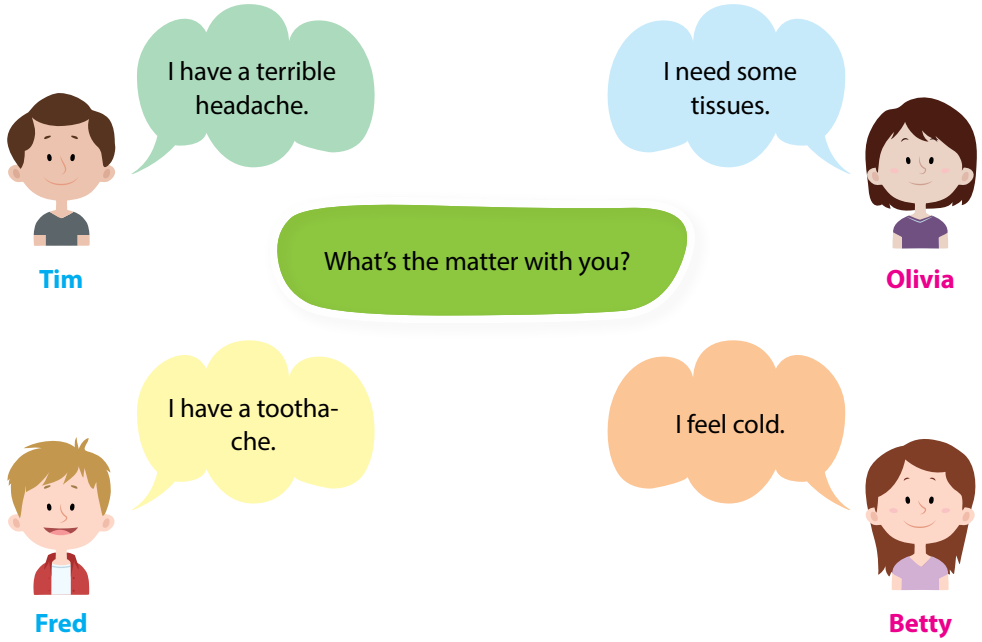

Who should see a dentist?

A) Tim B) Olivia C) Fred D) Betty

20.

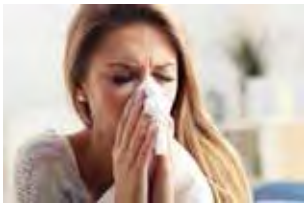
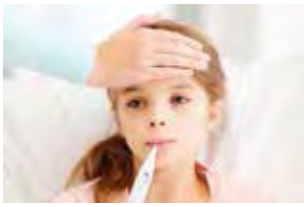
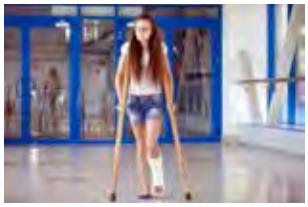

Which of the following DOES NOT match with one of the visuals above?

A) I have a runny nose.
B) I have a high fever.
C) I have a broken leg.
D) I have a cough.

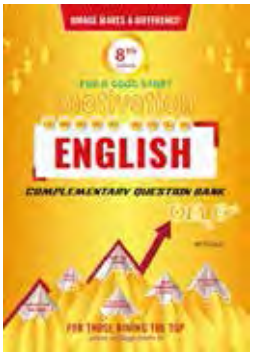
ENGLISH
COMPLEMENTARY QUESTION BANK

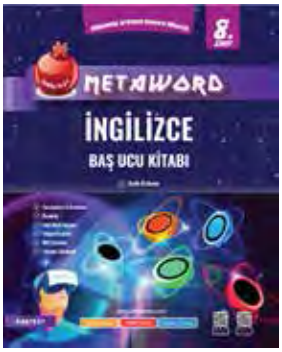
METAWORD
İNGİLİZCE
BAŞ UCU KİTABI

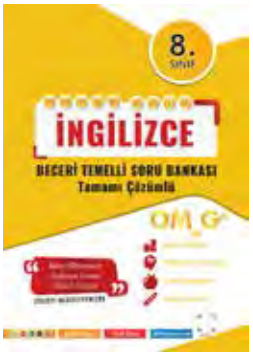
8.
İNGİLİZCE
BECERİ TEMELLİ SORU BANKASI
Tamamı Çözümlü

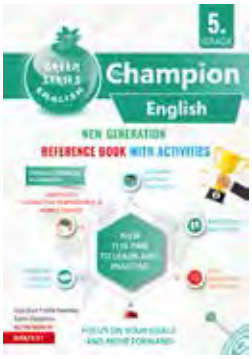
5.
Champion
English
NEW GENERATION
REFERENCE BOOK WITH ACTIVITIES

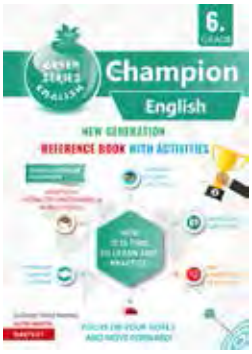
6.
Champion
English
NEW GENERATION
REFERENCE BOOK WITH ACTIVITIES

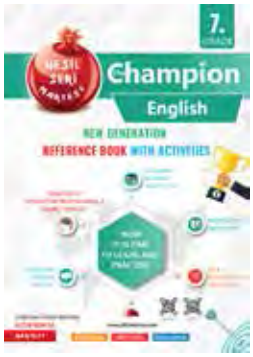
7.
Champion
English
NEW GENERATION
REFERENCE BOOK WITH ACTIVITIES

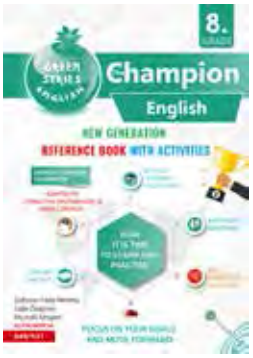
8.
Champion
English
NEW GENERATION
REFERENCE BOOK WITH ACTIVITIES

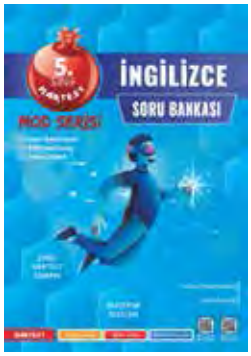
5.
İNGİLİZCE
SORU BANKASI
MOD SERİSİ

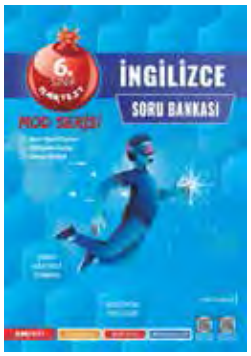
6.
İNGİLİZCE
SORU BANKASI
MOD SERİSİ

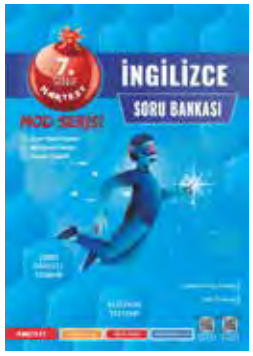
7.
İNGİLİZCE
SORU BANKASI
MOD SERİSİ

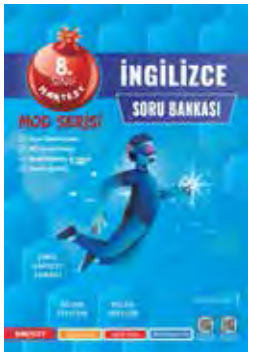
8.
İNGİLİZCE
SORU BANKASI
MOD SERİSİ

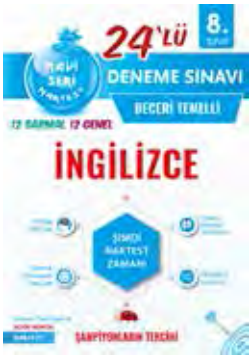
24'LÜ
8.
DENEME SINAVI
BECERİ TEMELLİ
İNGİLİZCE

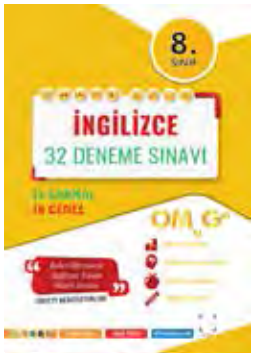
8.
İNGİLİZCE
32 DENEME SINAVI

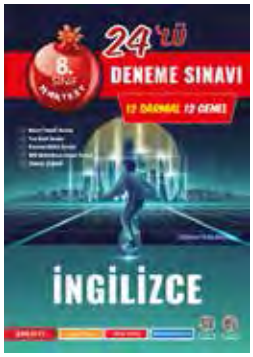
24'LÜ
8.
DENEME SINAVI
İNGİLİZCE

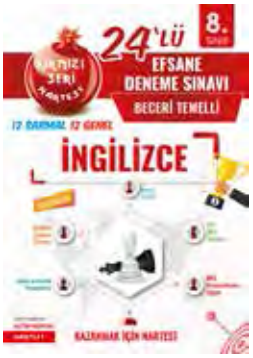
24'LÜ
8.
EFSANE
DENEME SINAVI
BECERİ TEMELLİ
İNGİLİZCE

İNGİLİZCE - 1 . DÖNEM

5. SINIF | CEVAP ANAHTARI

1.	D						
2.	A						
3.	B						
4.	D						
5.	D						
6.	B						
7.	C						
8.	A						
9.	B						
10.	B						
11.	A						
12.	A						
13.	C						
14.	B						
15.	C						
16.	B						
17.	B						
18.	A						
19.	C						
20.	D						

BAŞARININ GÜVENİLİR ADRESİ
NARTEST AİLESİ OLARAK TÜM ÖĞRENCİLERİMİZE
BAŞARILAR DİLERİZ!